Addition
Table of Contents

	Page
Adding by Counting Pictures	2
Adding by Numbers	7
Adding by Pictures and Numbers	12
Circle the Correct Number	17
10 Frame Adding	22

ADDING BY COUNTING PICTURES

Add and write the correct number inside the box

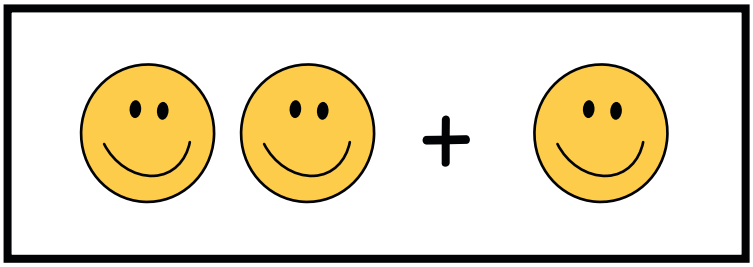

=

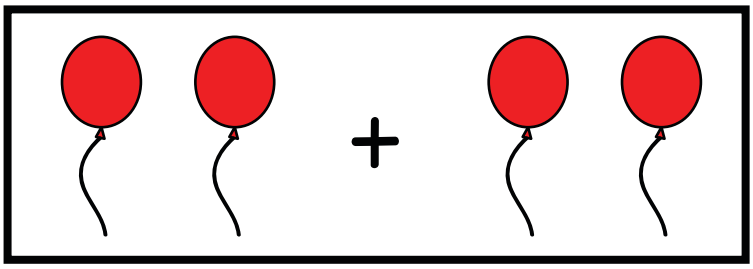

=

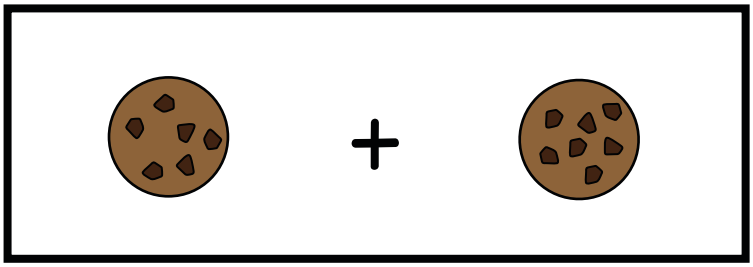

=

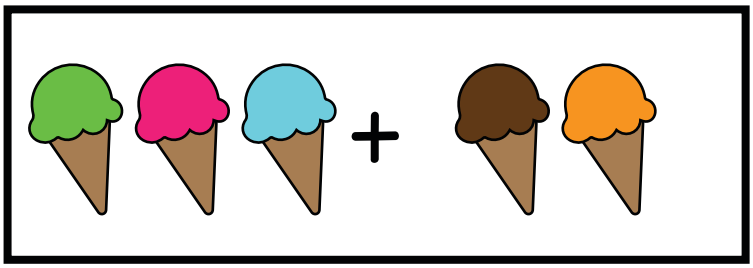

=

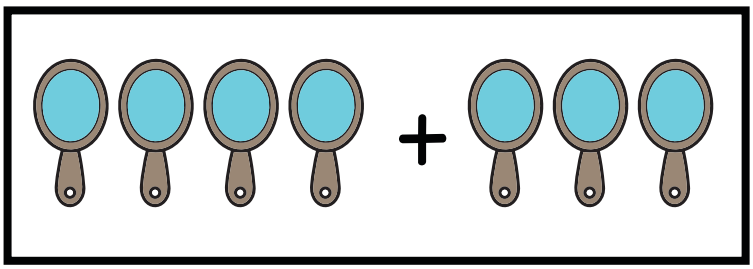

=

ADDING BY COUNTING PICTURES

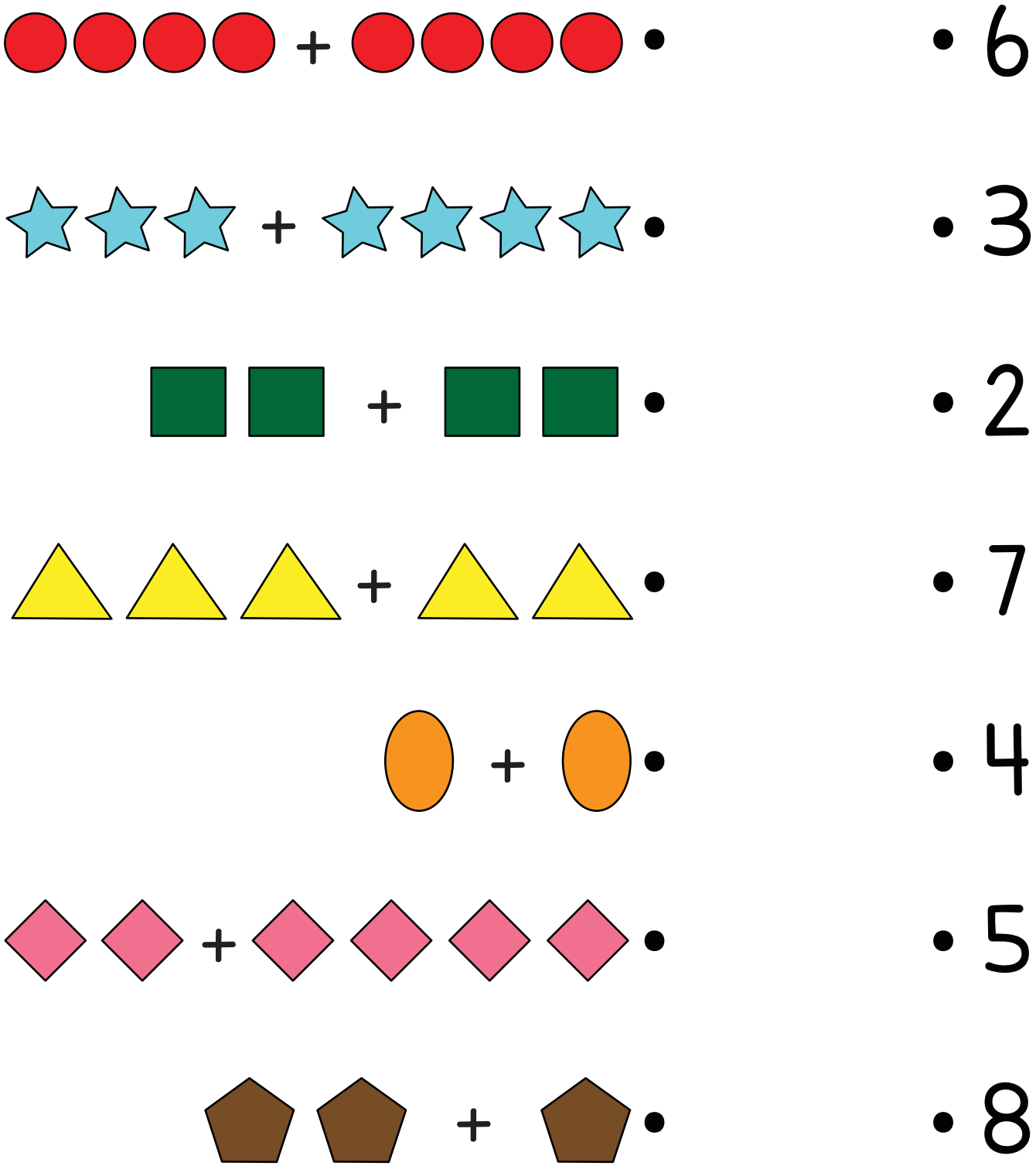

Add and draw a line to match with the correct number

ADDING BY COUNTING PICTURES

Add and color the correct number

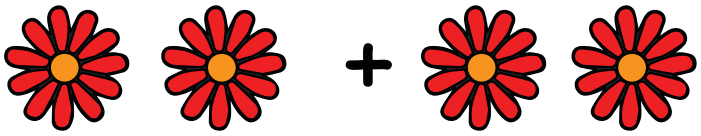

2	4

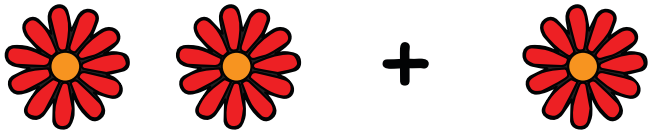

3	6

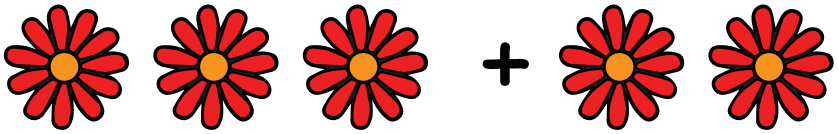

1	5

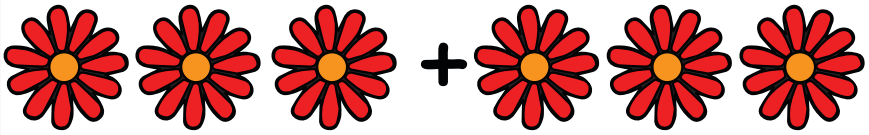

6	8

ADDING BY COUNTING PICTURES

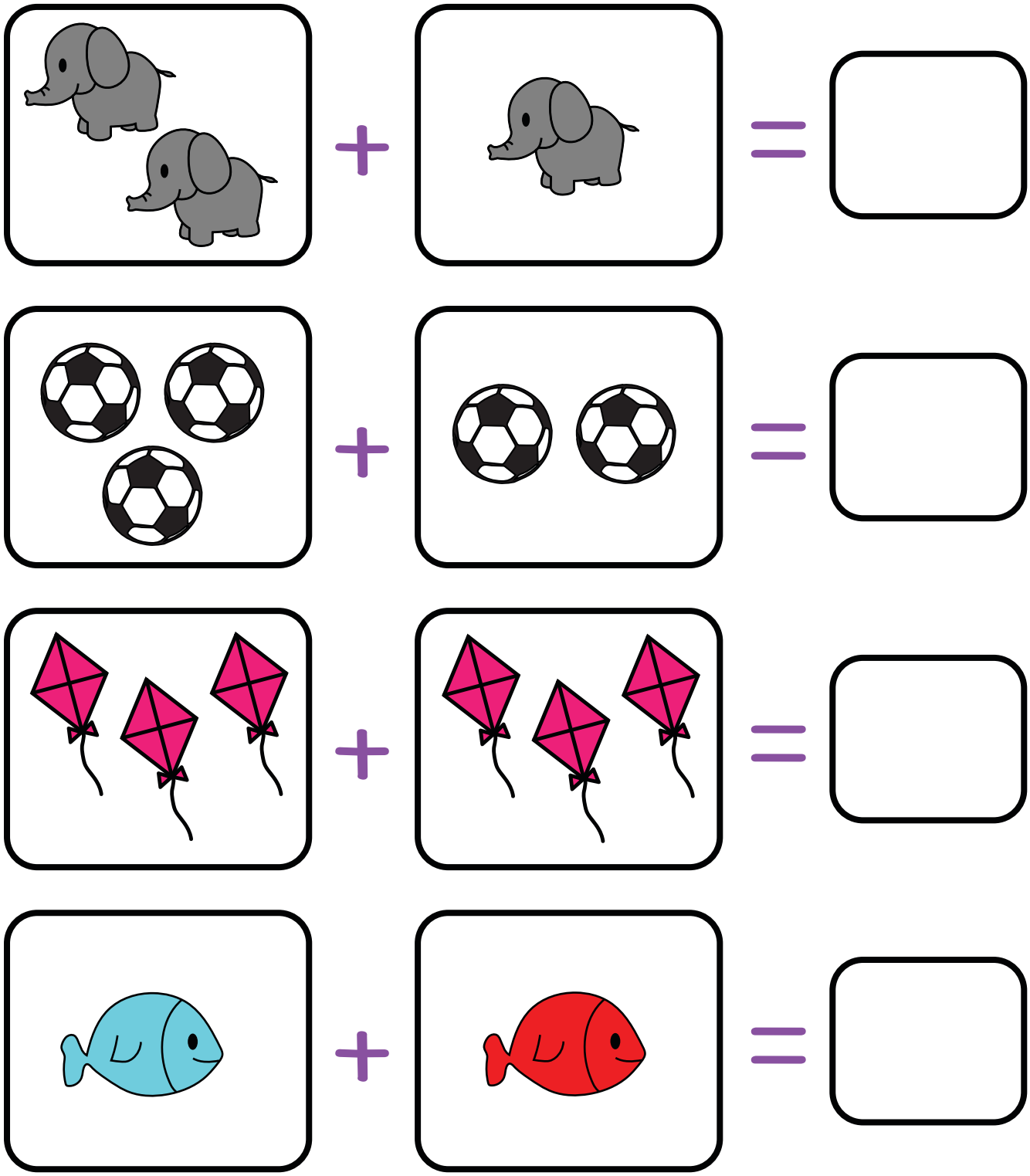

Add and write the correct number

ADDING BY COUNTING PICTURES

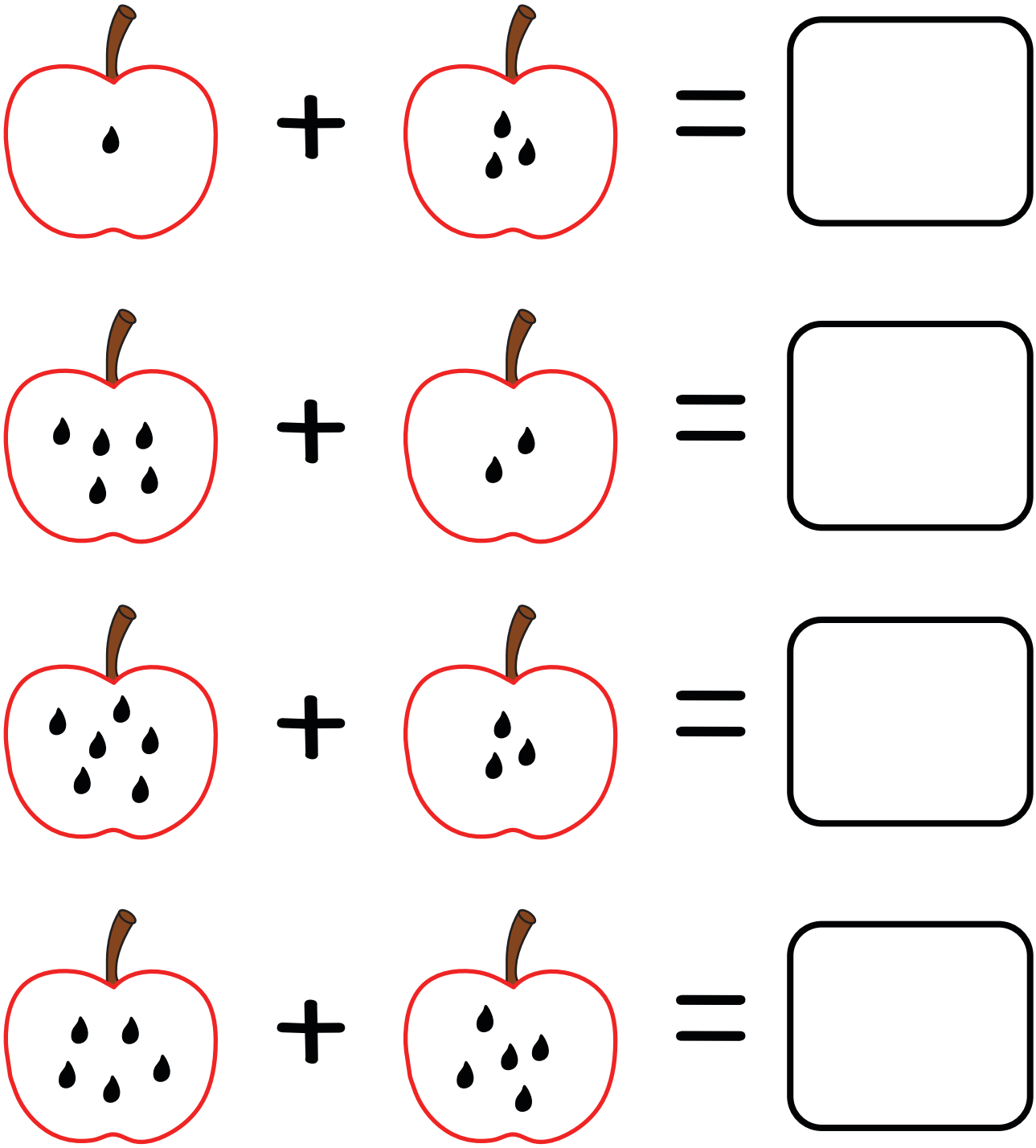

Add the seeds and write the correct number

ADDING BY NUMBERS

Color the rain drops according to the correct number

5 + 5 =

3 + 4 =

2 + 1 =

4 + 2 =

8 + 1 =

ADDING BY NUMBERS

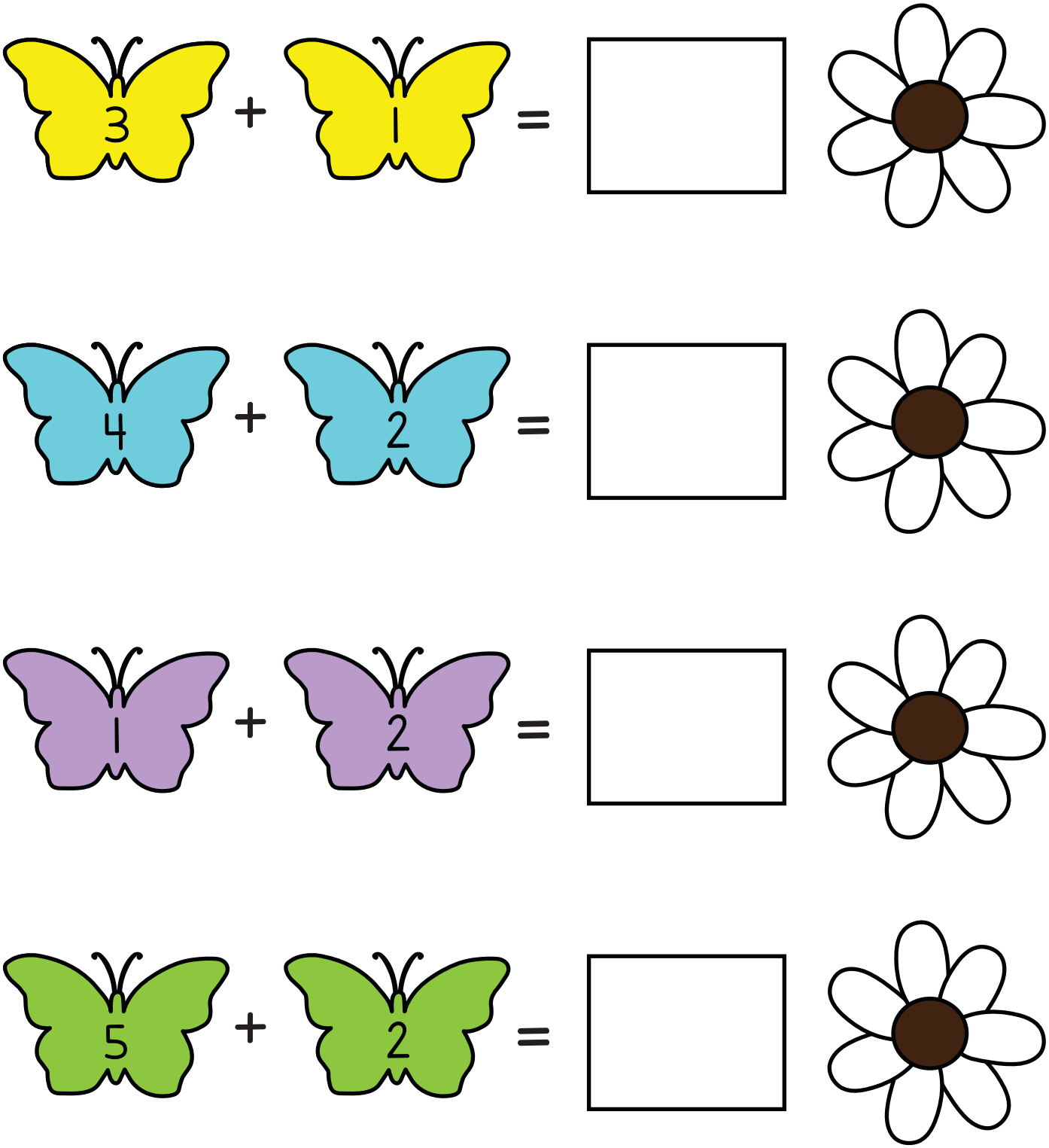

Write the correct number inside the box and color the petals according to the correct number

ADDING BY NUMBERS

Write the correct number inside the box and color the circles according to the correct number

2 + 8

= ☐

3 + 6

= ☐

4 + 1

= ☐

ADDING BY NUMBERS

Write the correct answer in the box, then connect the number to correct number of shapes

2 + 1 = ☐ •

4 + 4 = ☐ •

2 + 3 = ☐ •

6 + 4 = ☐ •

1 + 1 = ☐ •

• 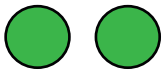

• 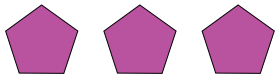

• 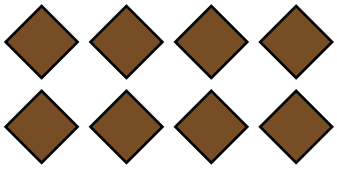

• 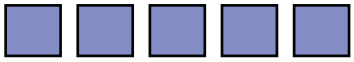

• 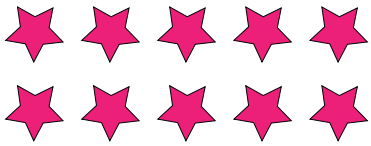

ADDING BY NUMBERS

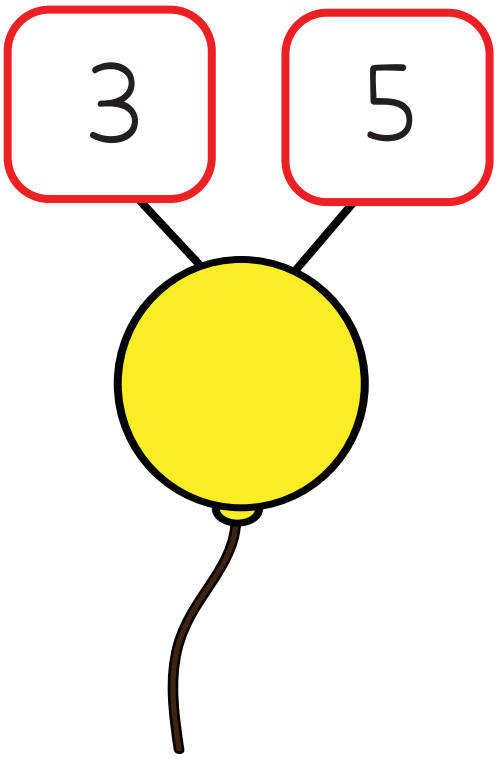

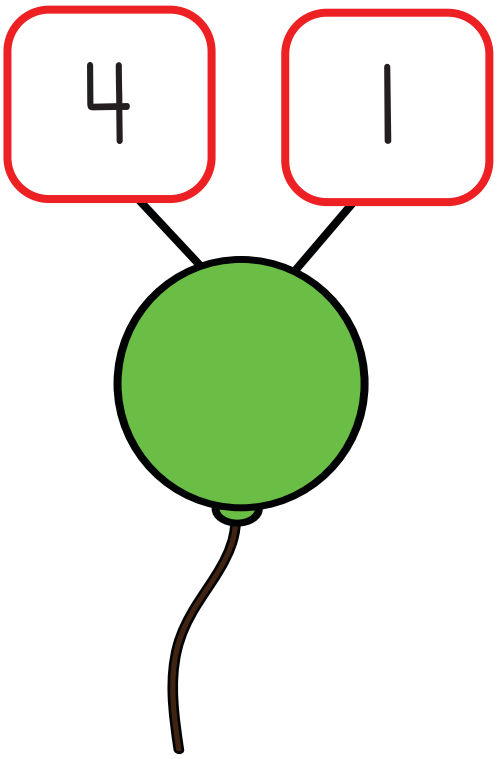

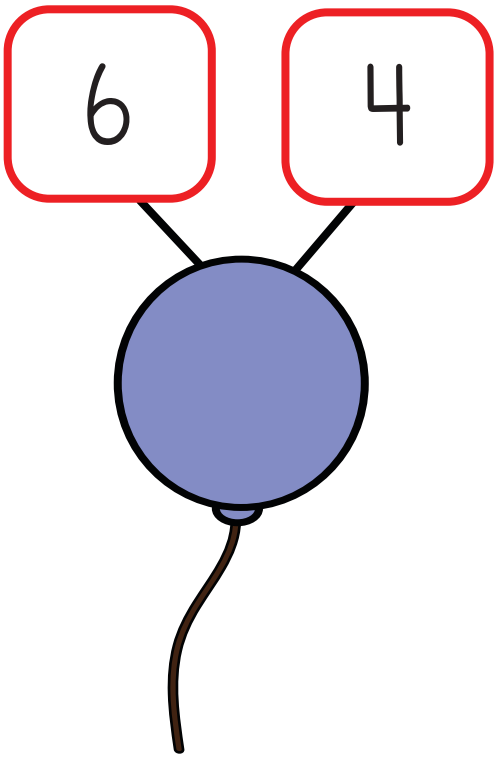

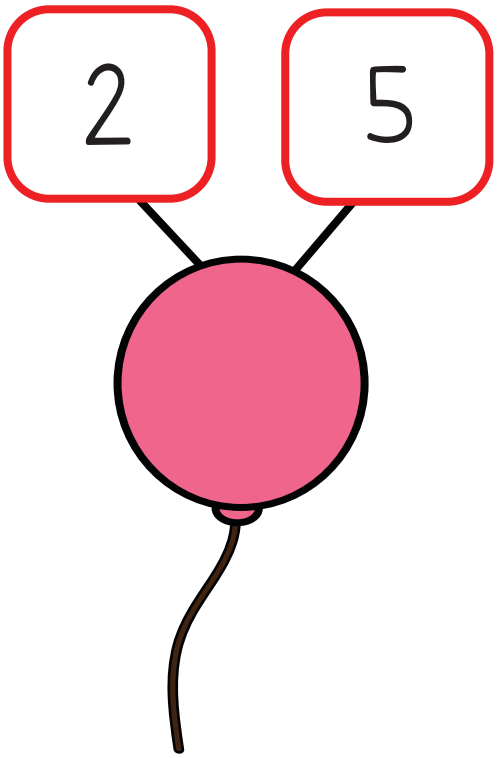

Add and write the correct number inside the balloon

ADDING BY PICTURES AND NUMBERS

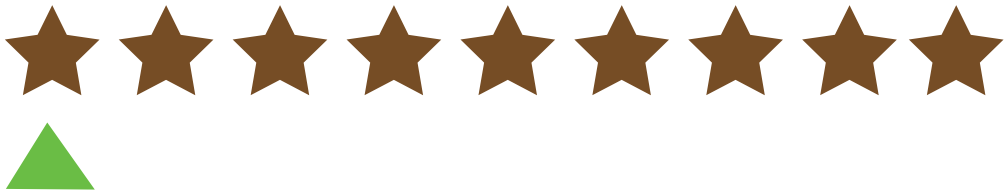

9 + 1 = _____

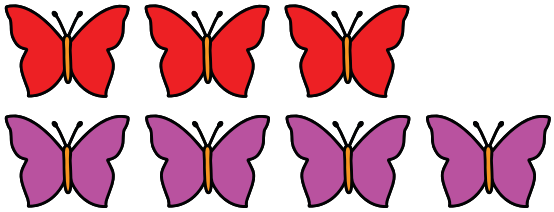

3 + 4 = _____

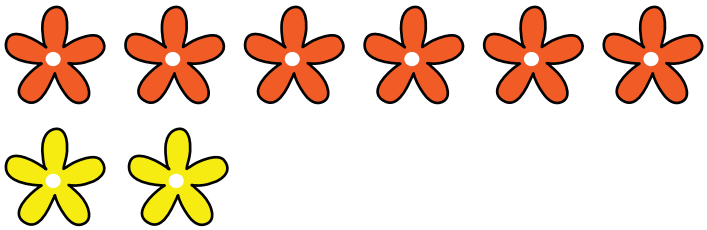

6 + 2 = _____

ADDING BY PICTURES AND NUMBERS

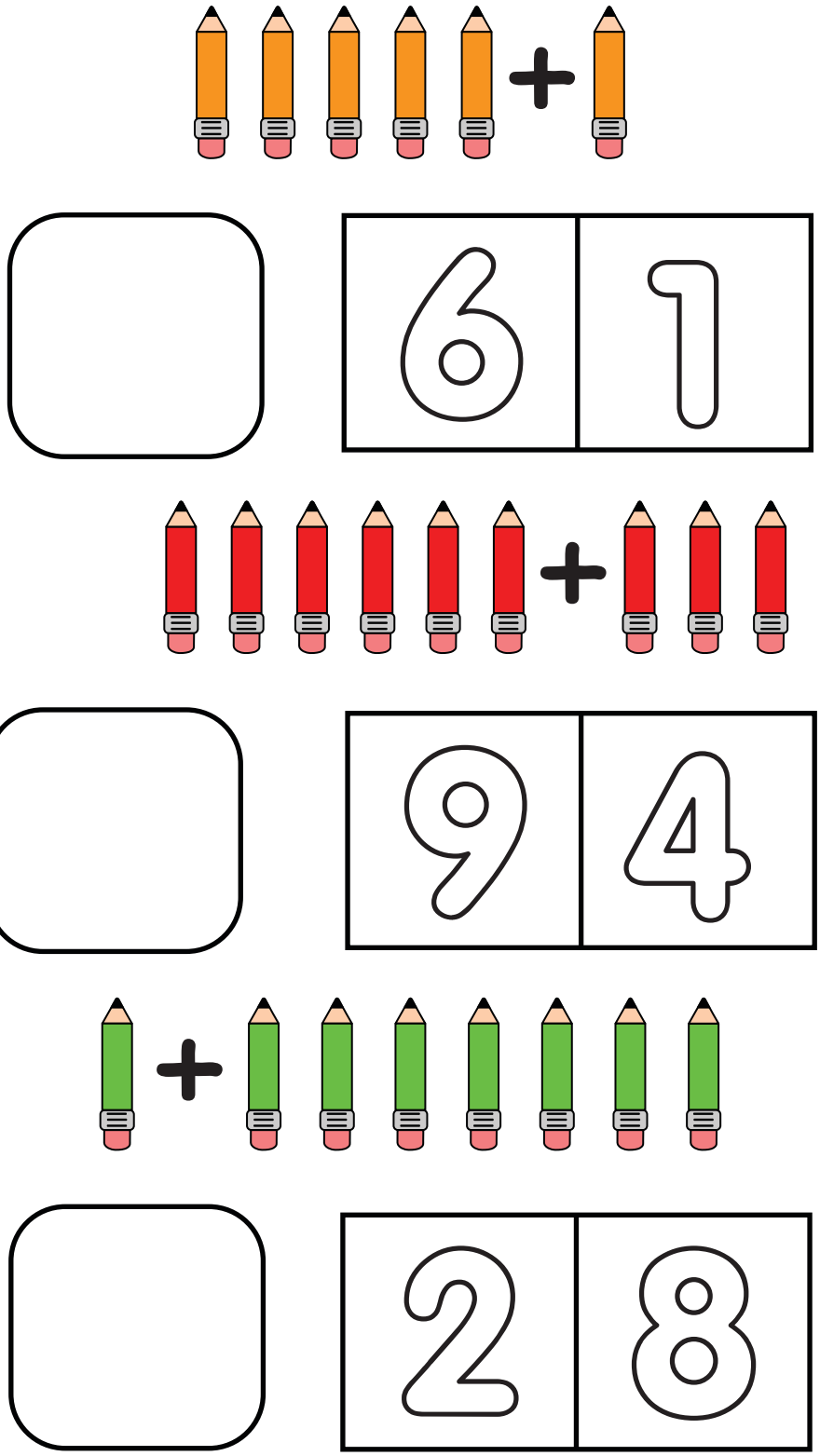

Add, write and color the number

ADDING BY PICTURES AND NUMBERS

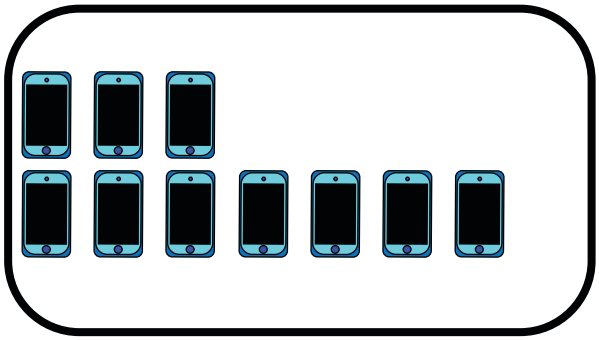

Add and write number

=

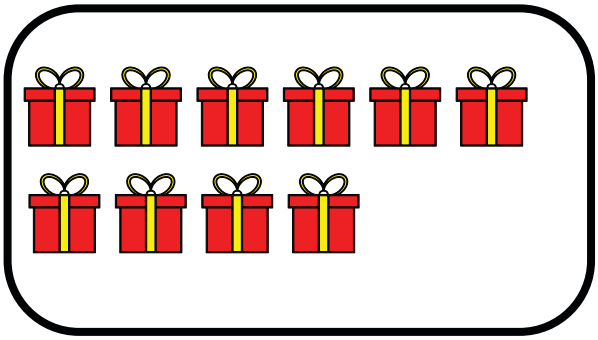

3 + 7

=

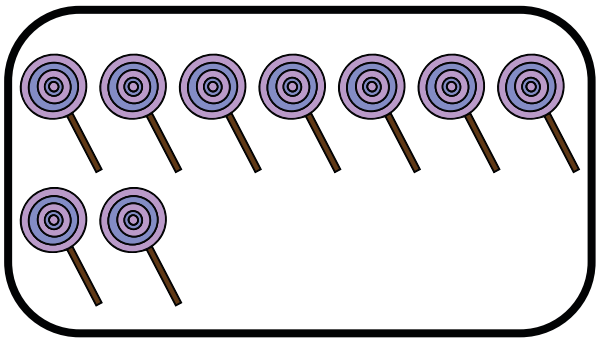

6 + 4

=

ADDING BY PICTURES AND NUMBERS

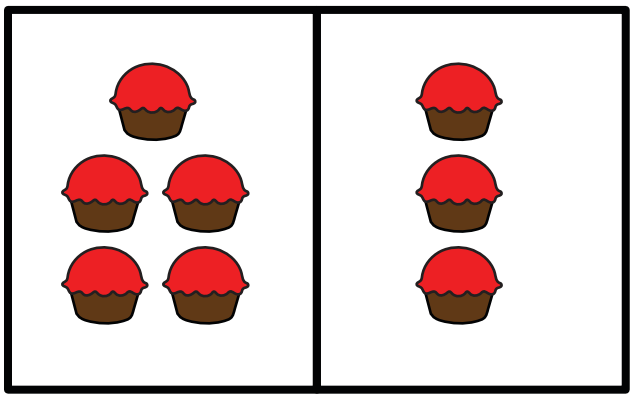

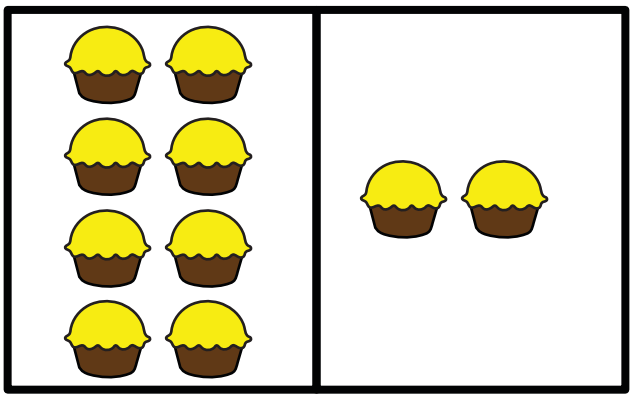

Count the cupcakes to add and write the number

5 + 3 = ☐

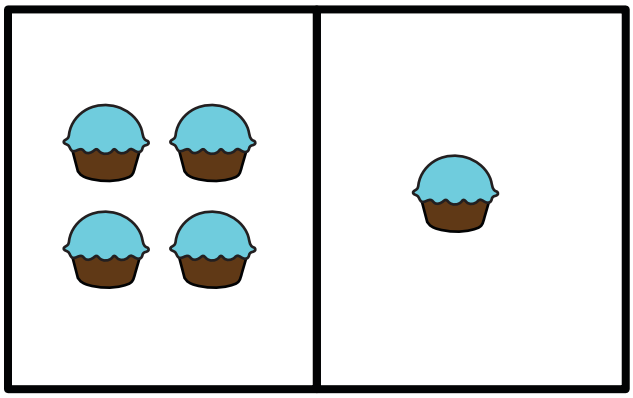

8 + 2 = ☐

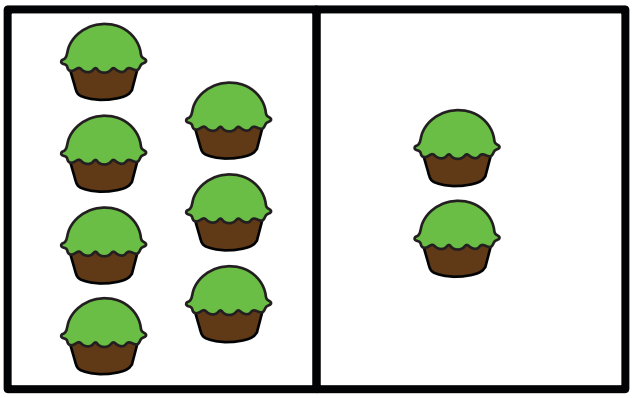

4 + 1 = ☐

7 + 2 = ☐

ADDING BY PICTURES AND NUMBERS

Count the candles to add and write the correct number

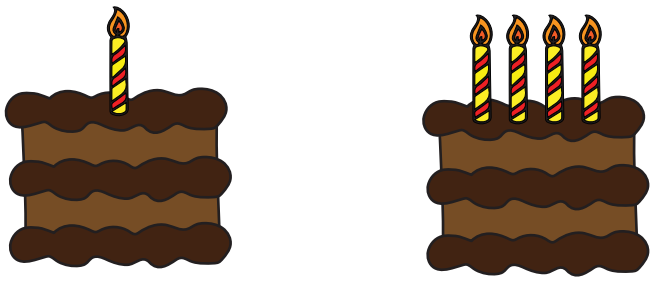

1 + 4 =

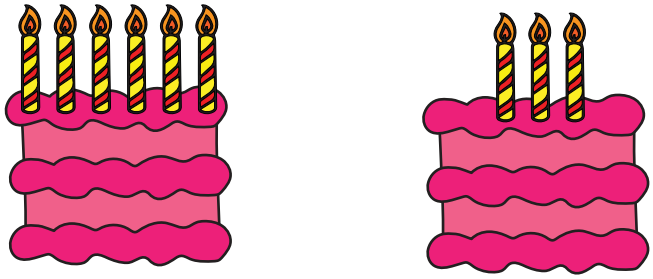

6 + 3 =

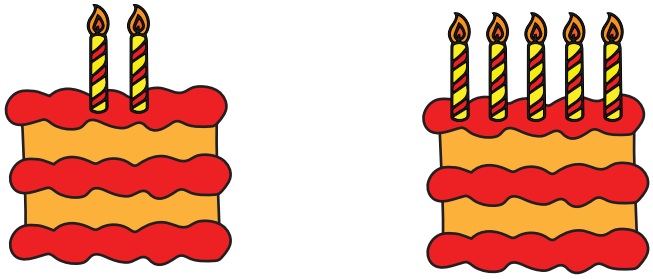

2 + 5 =

CIRCLE THE CORRECT NUMBER

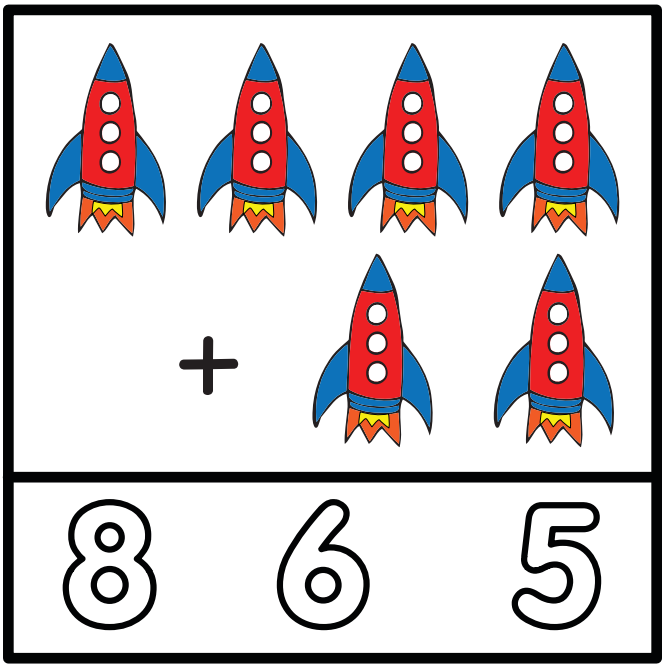

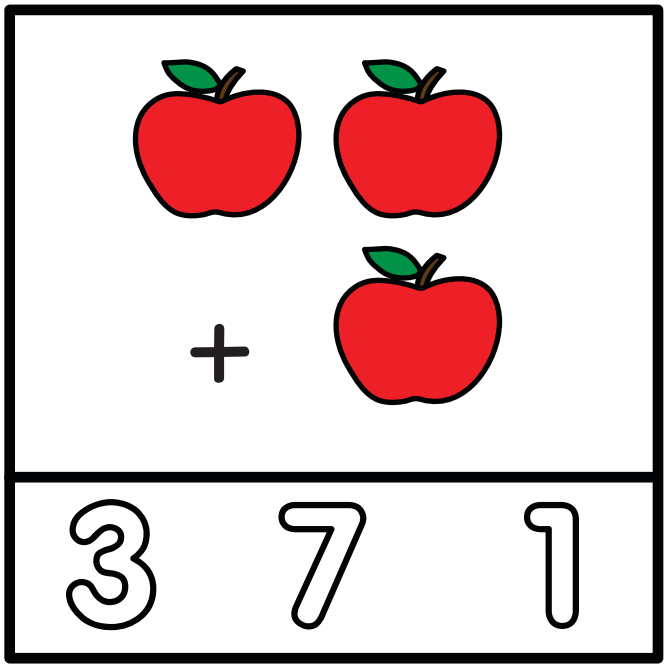

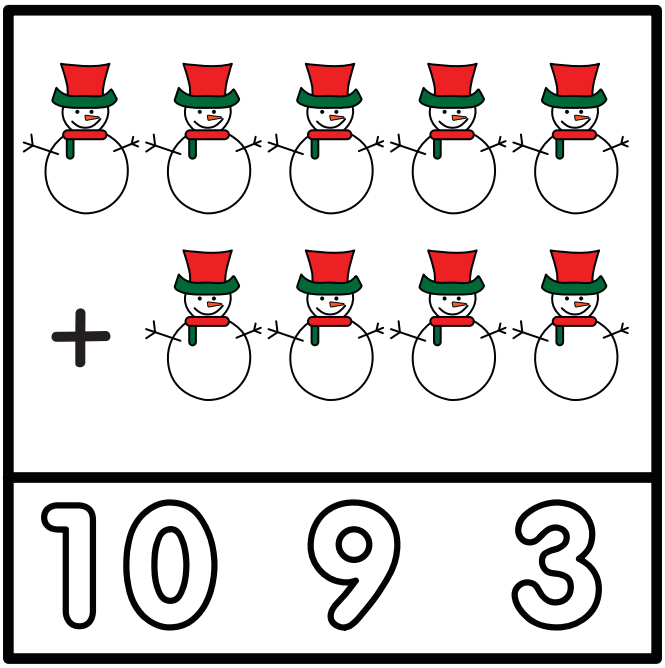

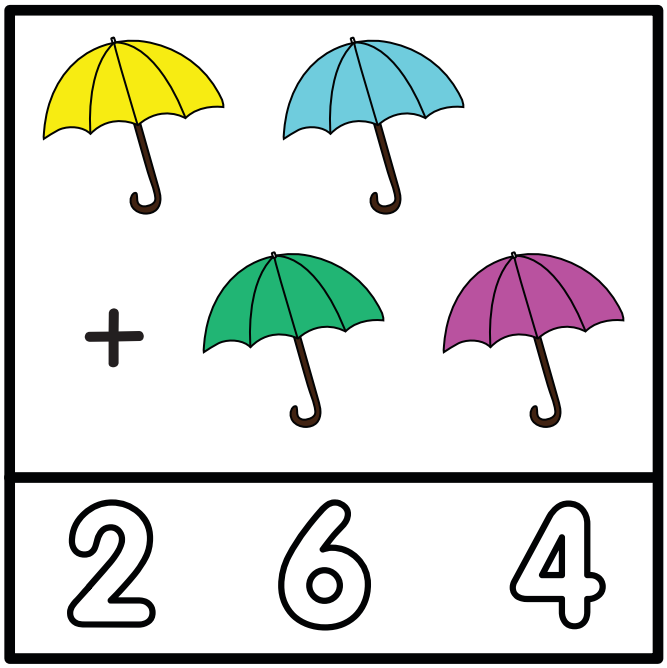

Count, color and circle the correct number

CIRCLE THE CORRECT NUMBER

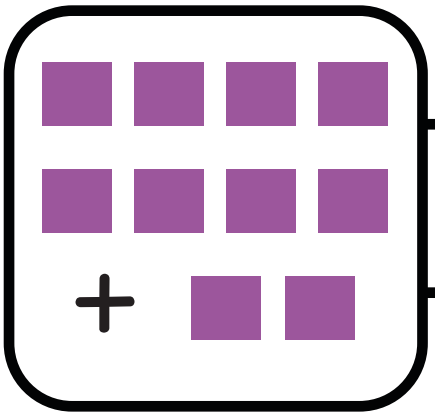

Count and circle the correct number

8 10 6

4 7 5

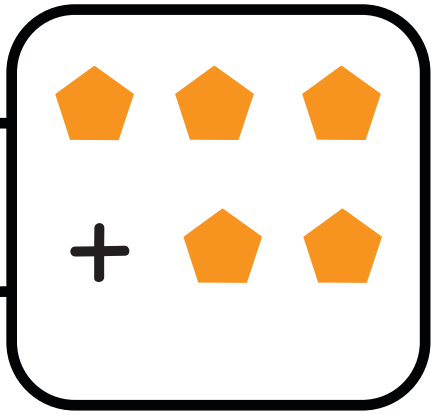

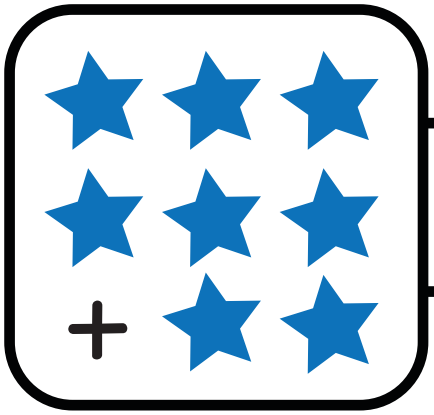

9 8 2

6 4 3

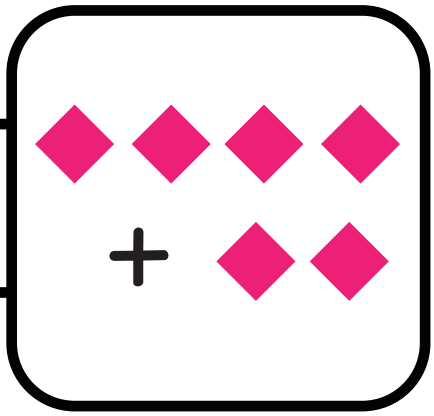

CIRCLE THE CORRECT NUMBER

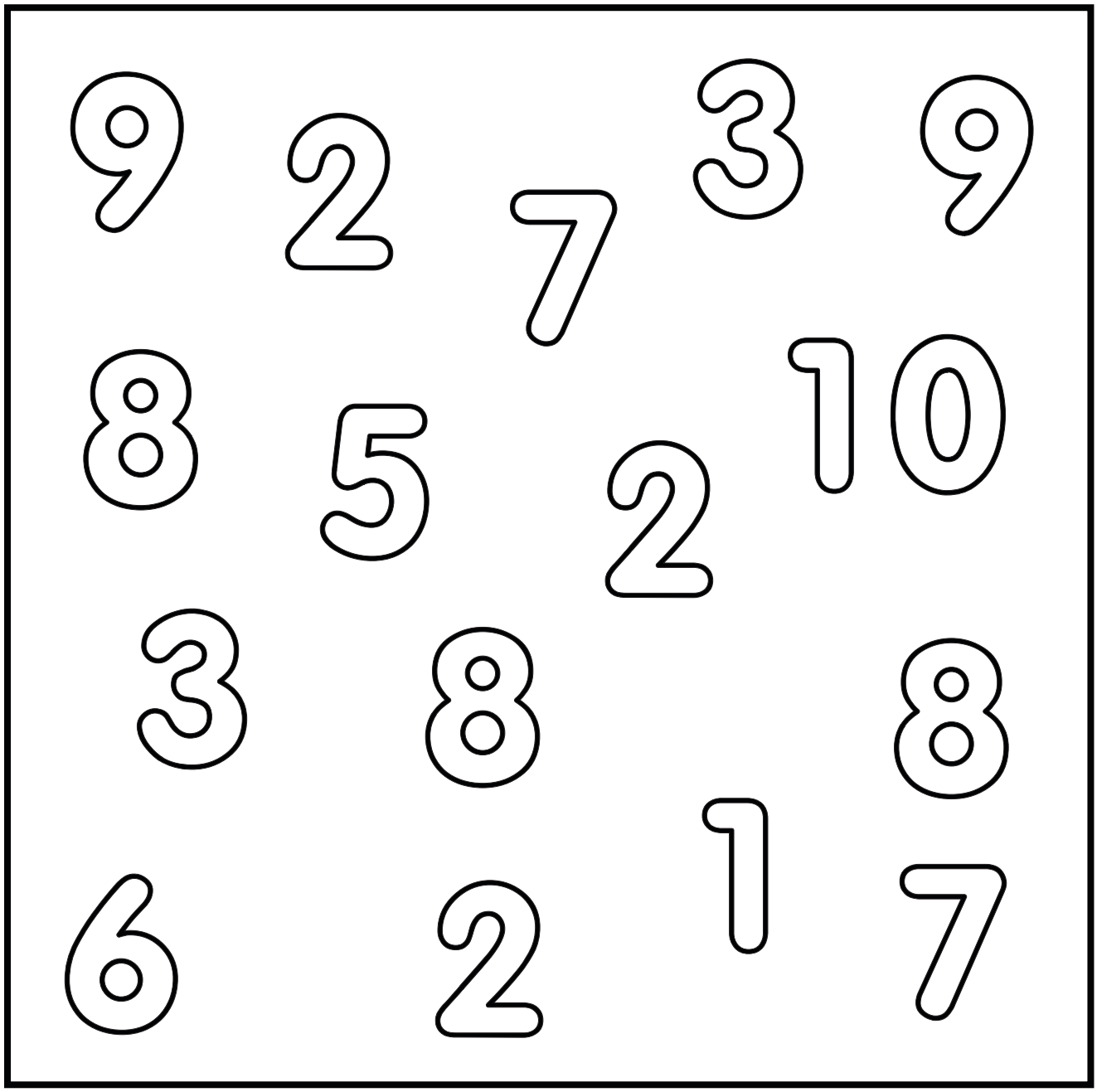

Circle and color the correct number

Find: 8, 2, 3

CIRCLE THE CORRECT NUMBER

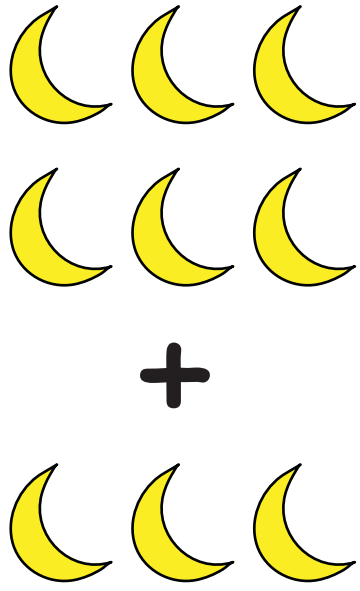

Count and circle the correct number

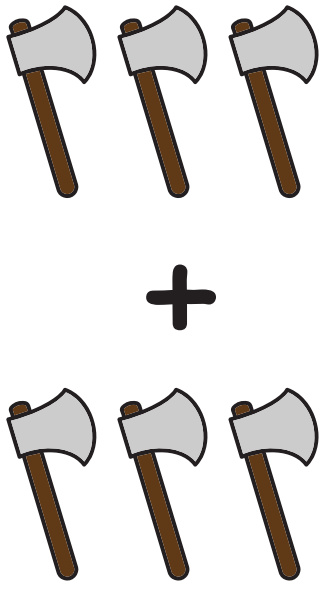

5

12

+

9

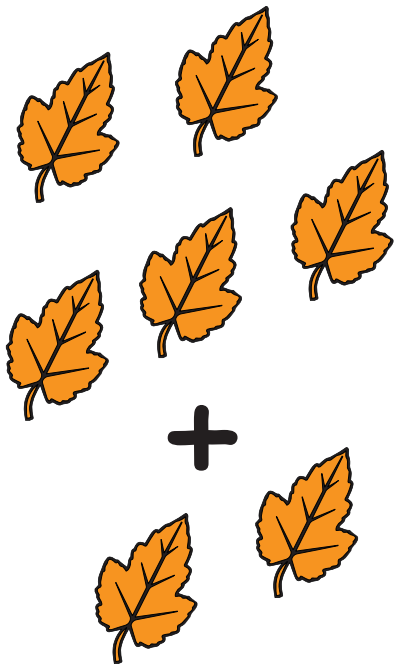

6

+

3

10

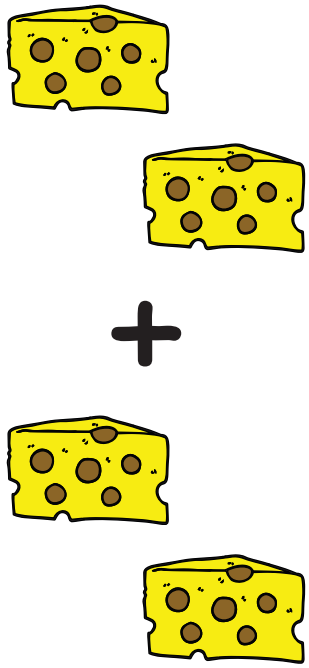

7

3

+

5

2

+

8

4

CIRCLE THE CORRECT NUMBER

Count and circle the correct number

5 2 10	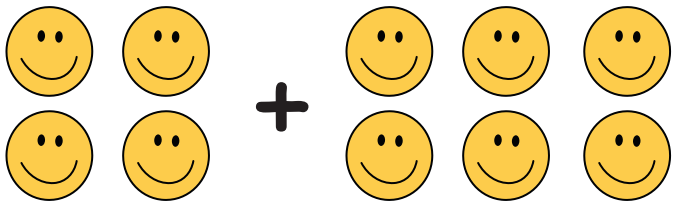
8 4 3	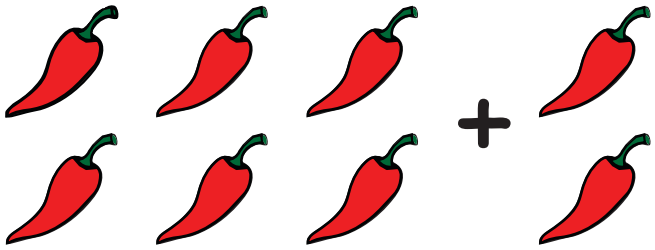
3 6 8	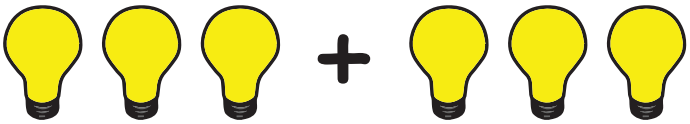
7 4 1	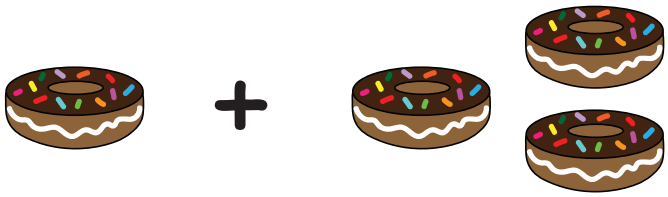
9 5 2	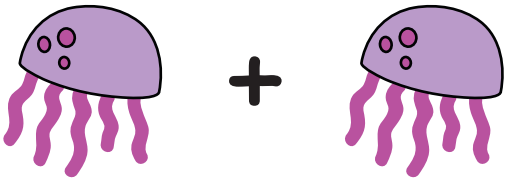

10 FRAME ADDING

Solve the addition problem. Use the picture for help

3 + 4 =

6 + 2 =

4 + 1 =

2 + 7 =

10 FRAME ADDING

Solve the addition problem. Use the picture for help

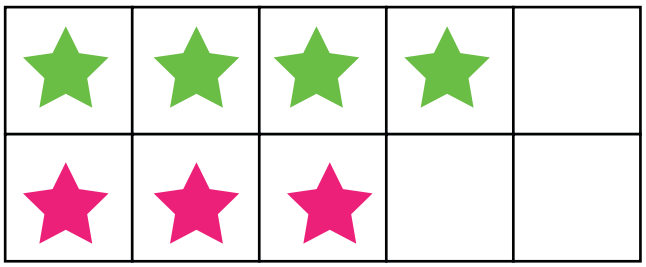

4 + 3 = ☐

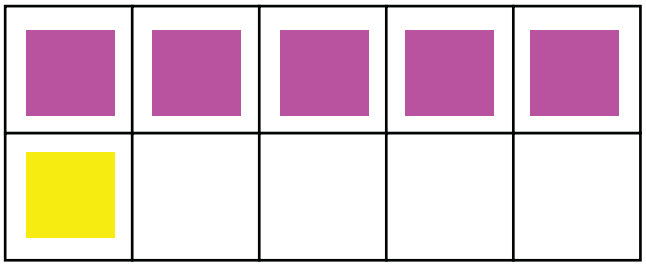

5 + 1 = ☐

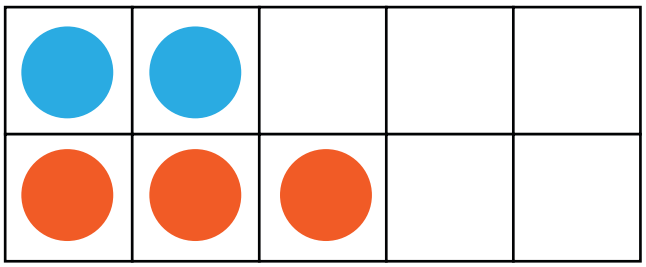

2 + 3 = ☐

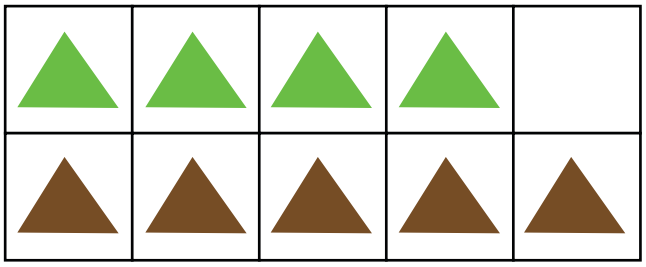

4 + 5 = ☐

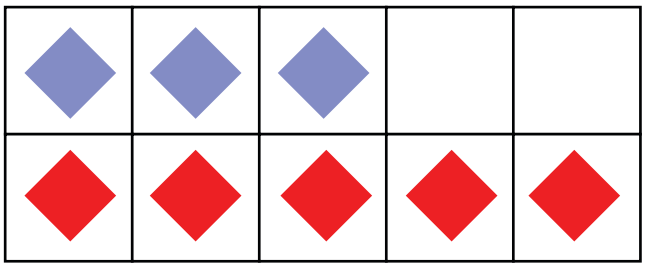

3 + 5 = ☐

10 FRAME ADDING

Solve the addition problem. First one is done for you

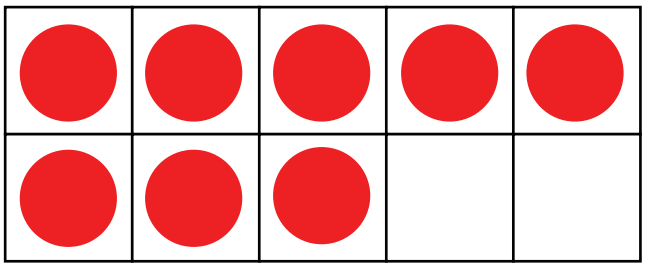

8 + 2 = 10

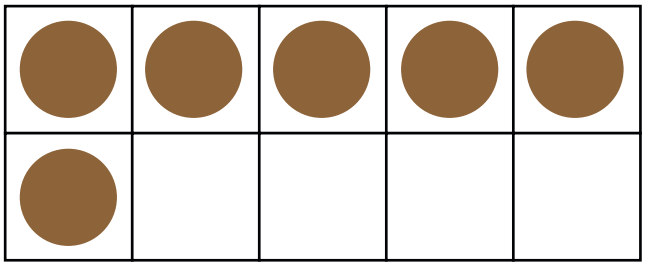

6 + ___ = 10

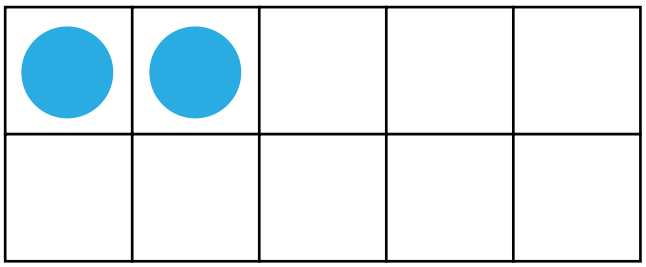

2 + ___ = 10

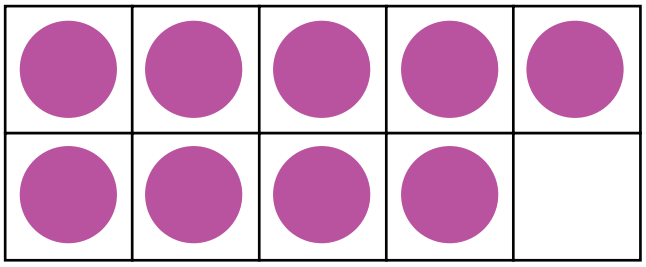

9 + ___ = 10

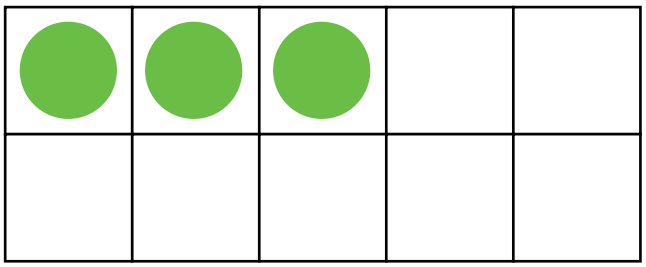

3 + ___ = 10

5 FRAME ADDING

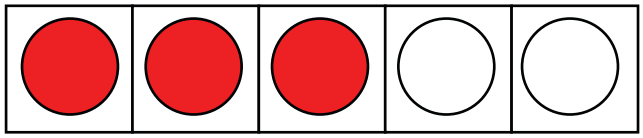

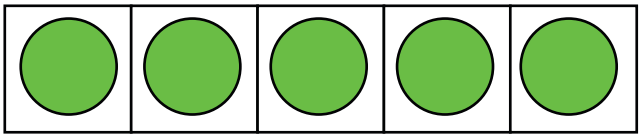

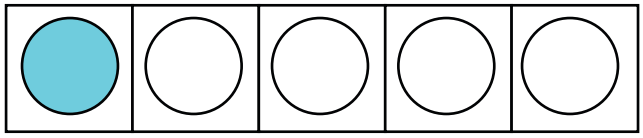

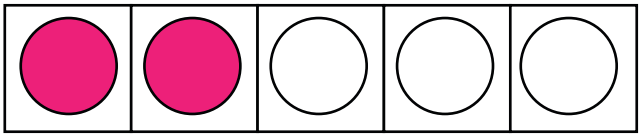

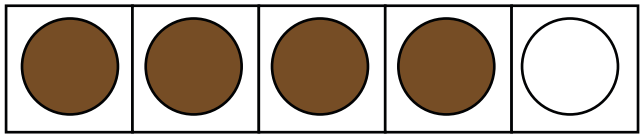

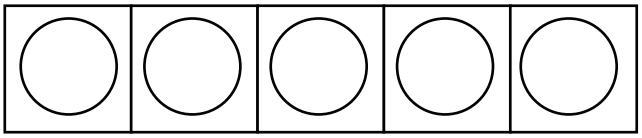

Cut and paste the addition to the matching frame

0 + 5 = 5

3 + 2 = 5

2 + 3 = 5

4 + 1 = 5

5 + 0 = 5

1 + 4 = 5

10 FRAME ADDING

Count the cookies and color the correct number

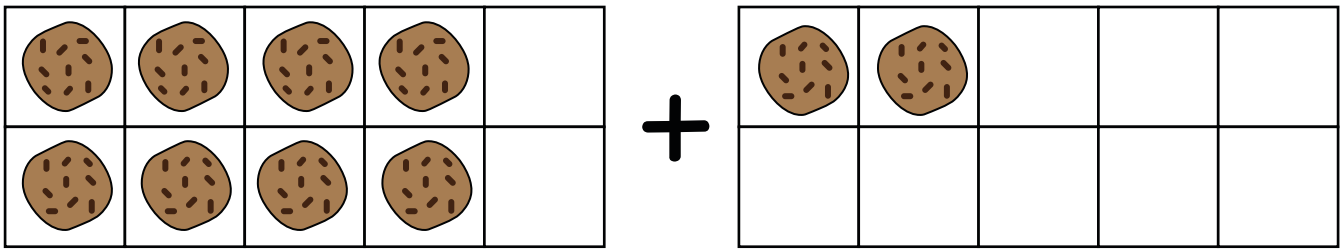

8 5 10

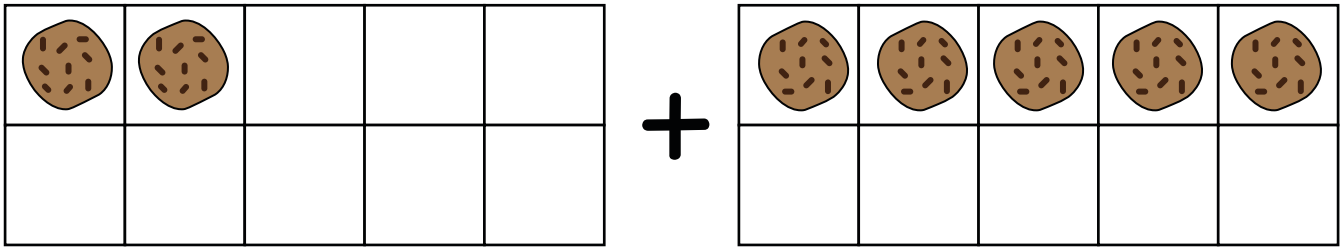

7 9 14

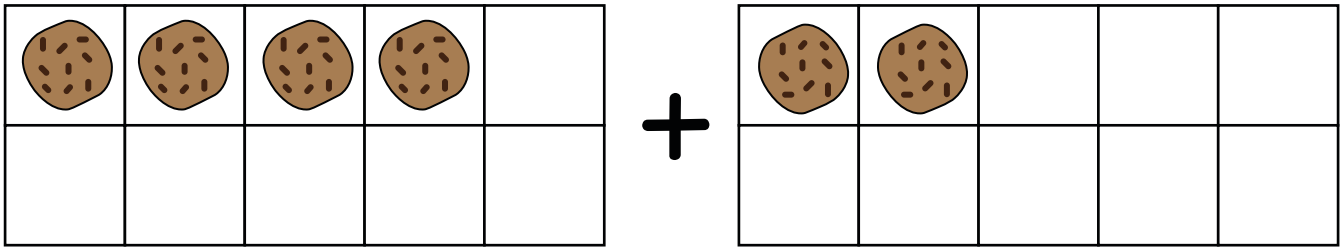

2 6 3